spiegel de vormen

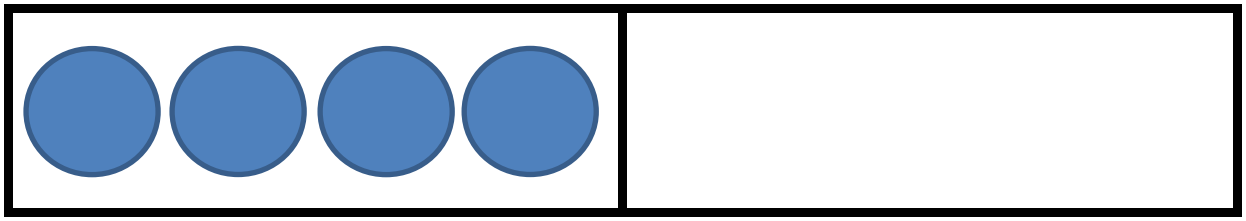

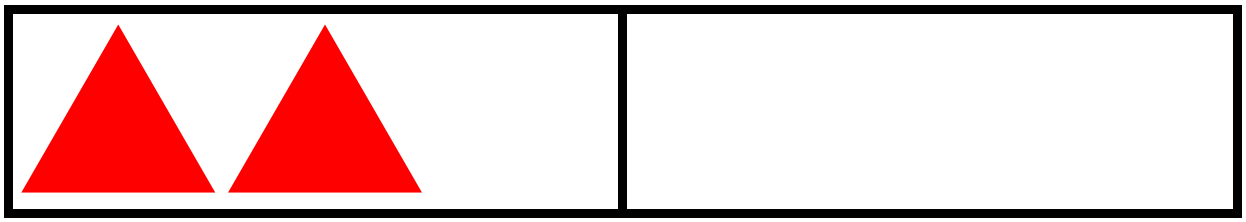

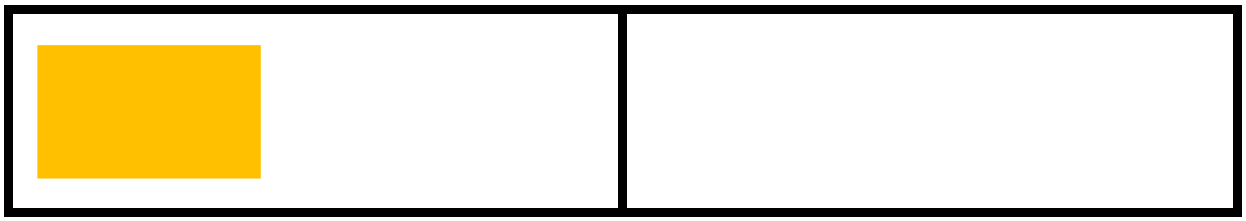

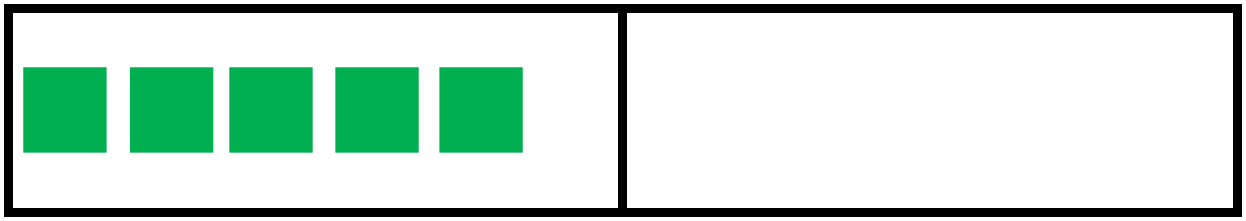

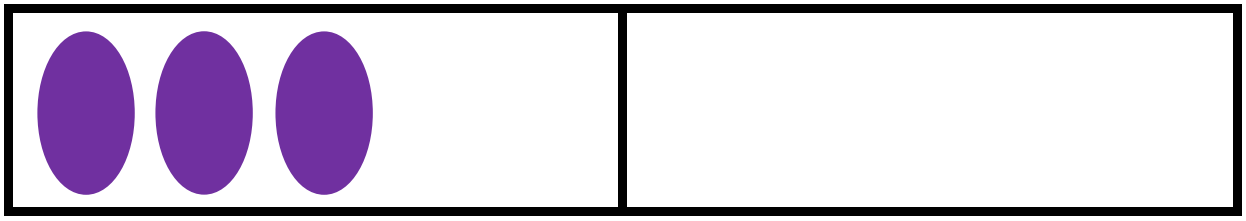

Leg een spiegel op de dikke lijn in het midden.
Teken wat je ziet aan de rechterkant. Hoeveel heb je nu samen?

Naam: