hoeveel zijn het?

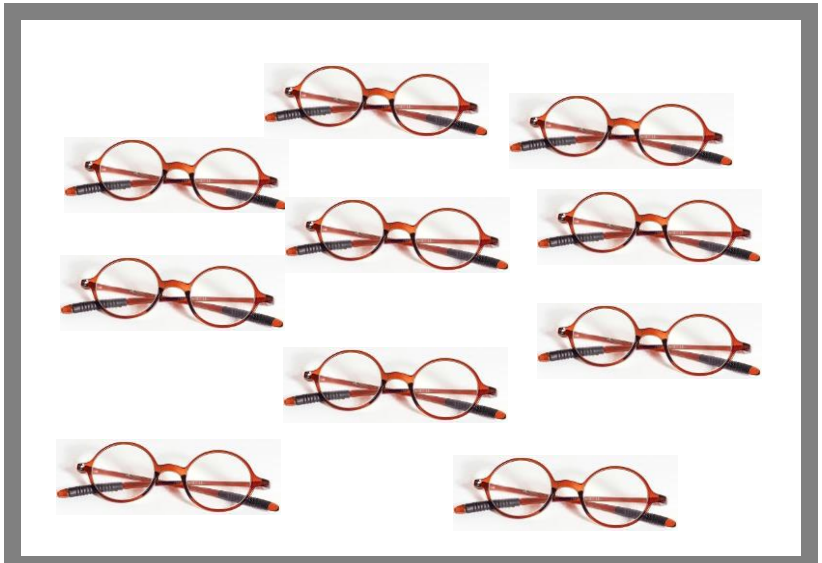

10	12	9

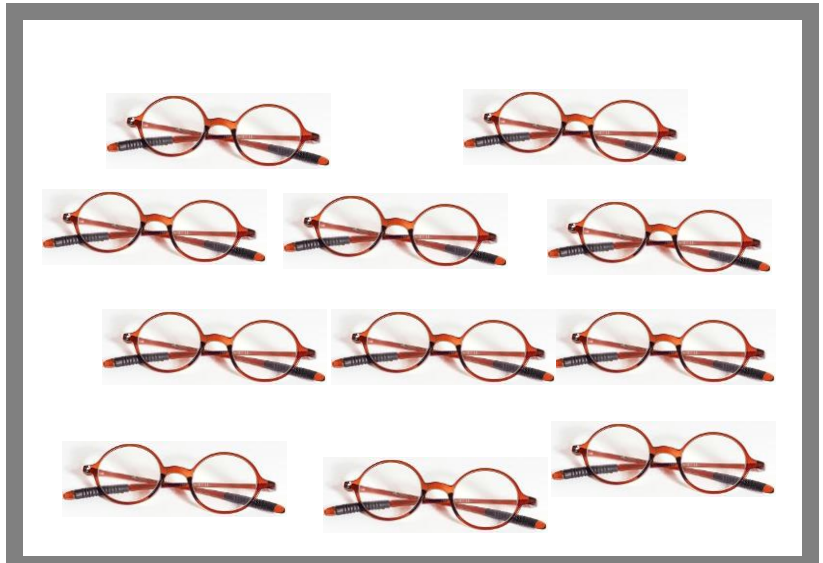

12	10	11

hoeveel zijn het?

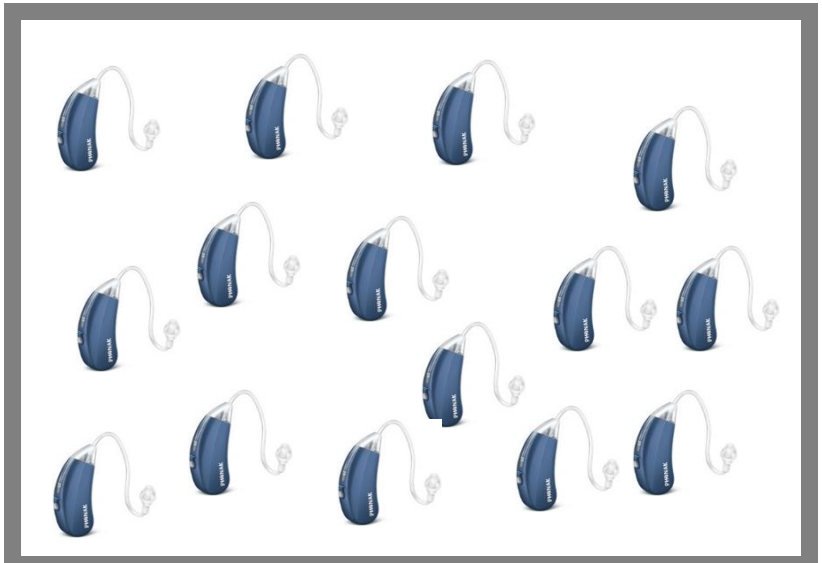

14	15	13

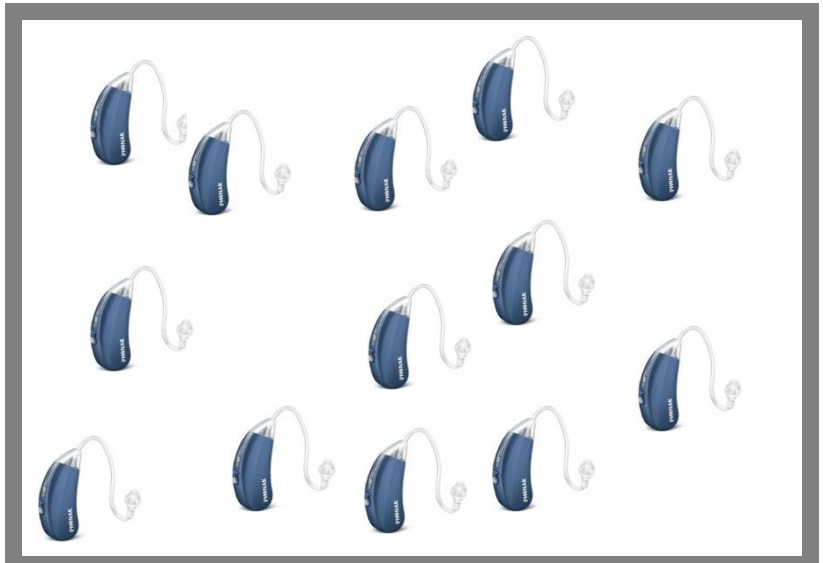

13	16	14

hoeveel zijn het?

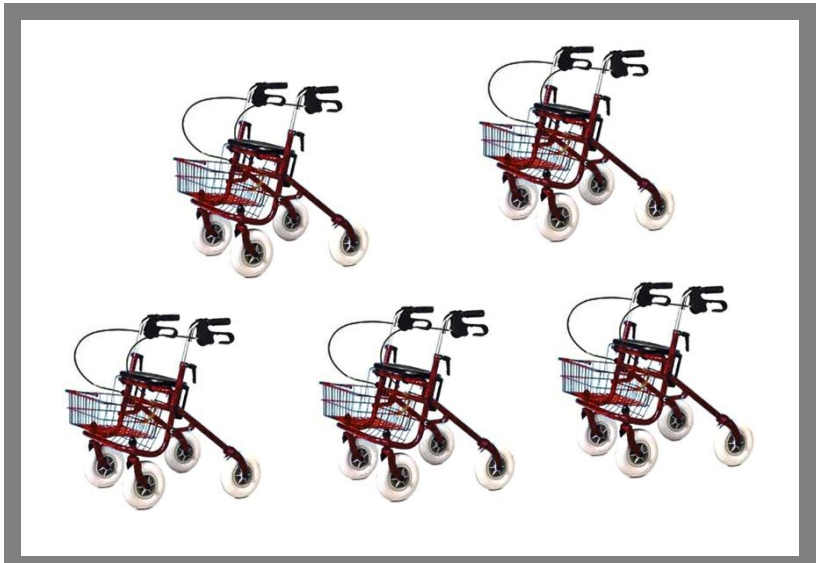

7	9	5

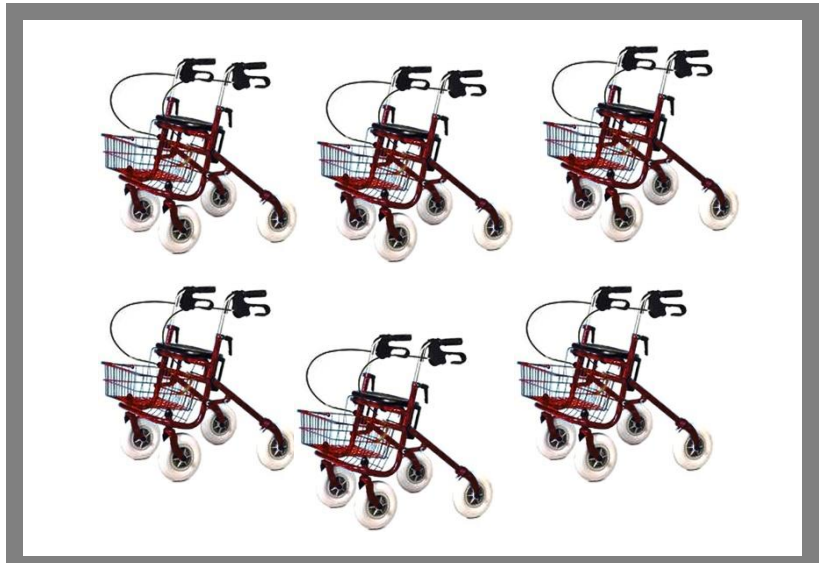

6	3	9

hoeveel zijn het?

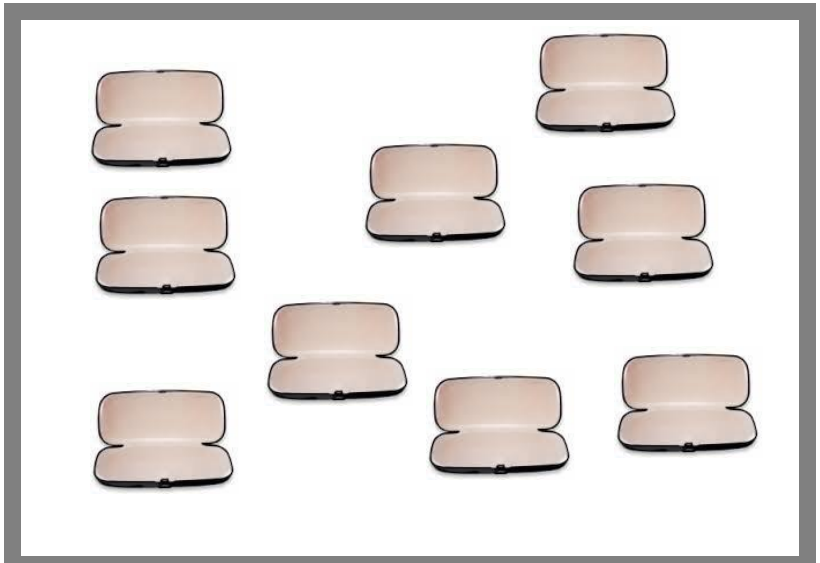

8	5	9

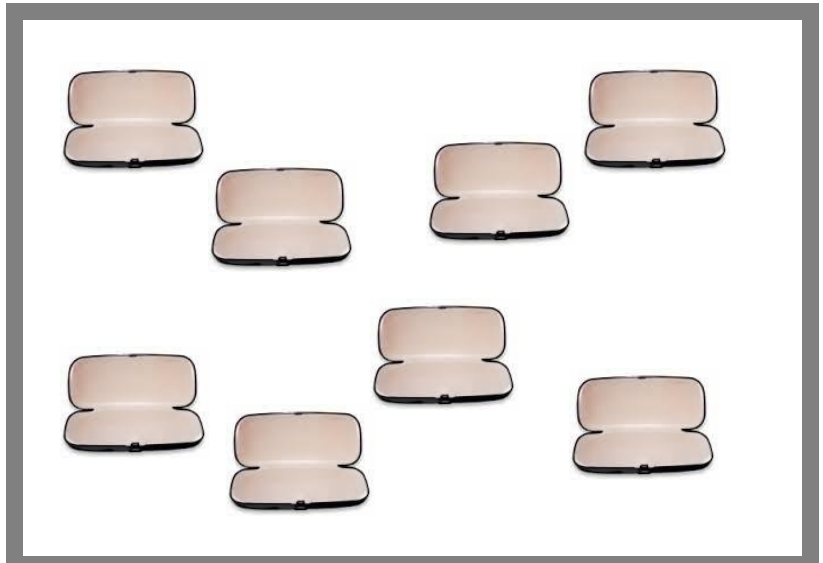

7	3	8

hoeveel zijn het?

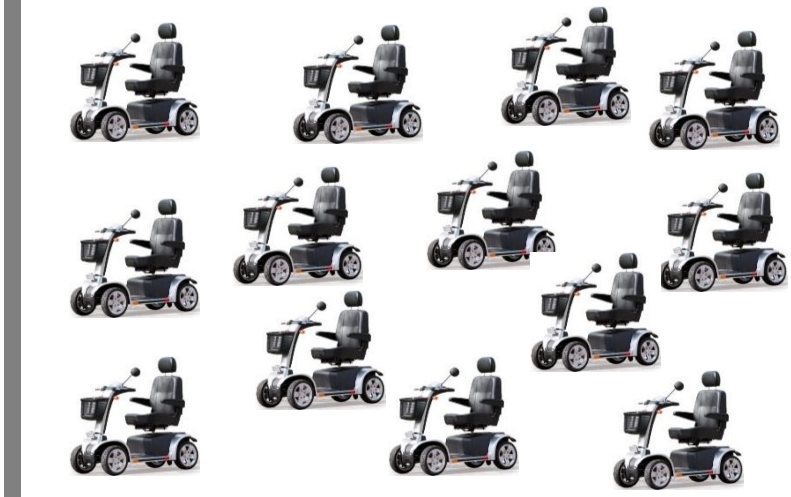

14	12	13

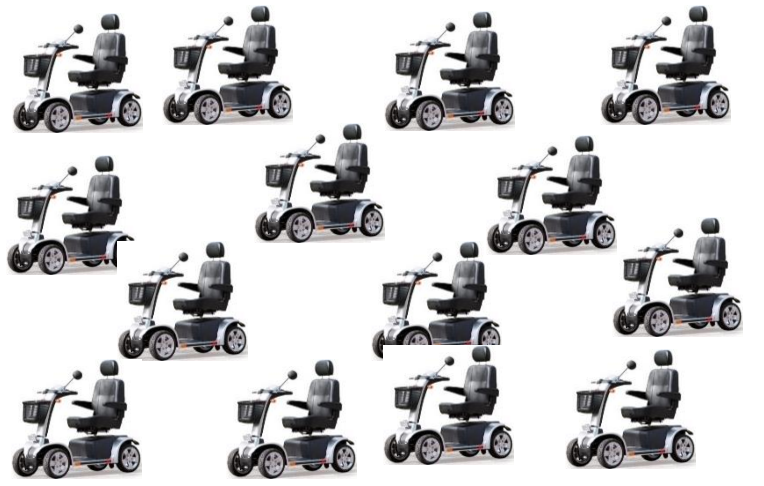

14	16	15

hoeveel zijn het?

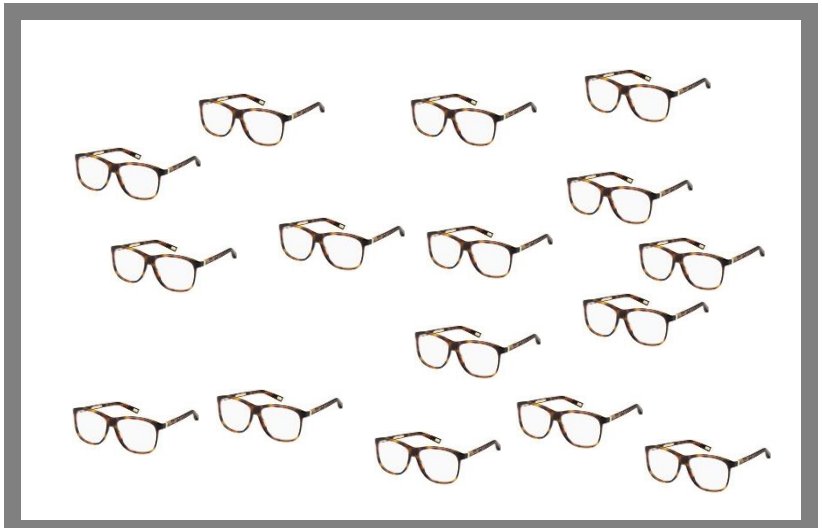

13	15	16

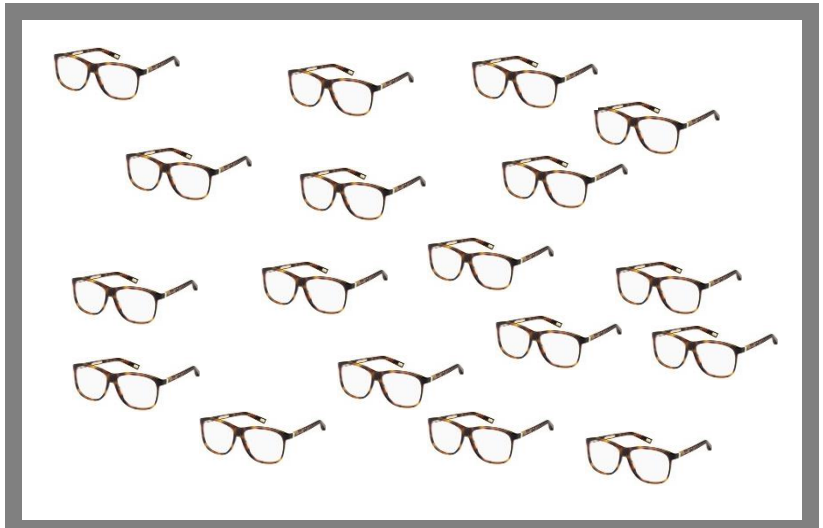

16	18	17