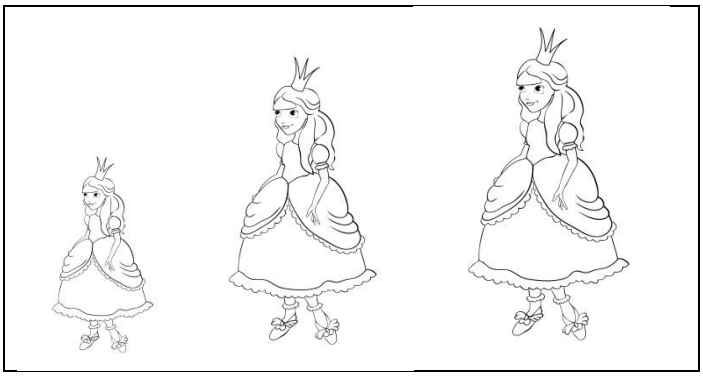

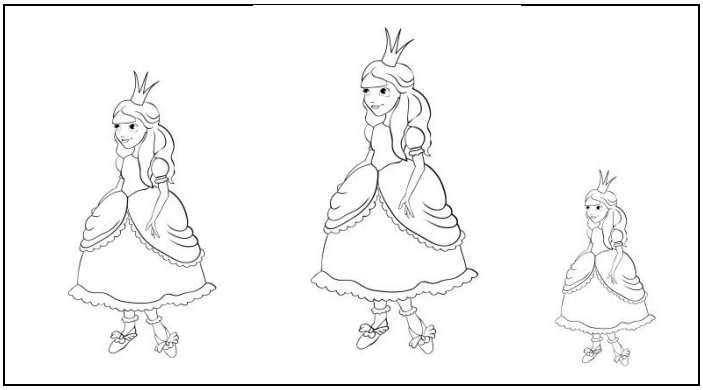

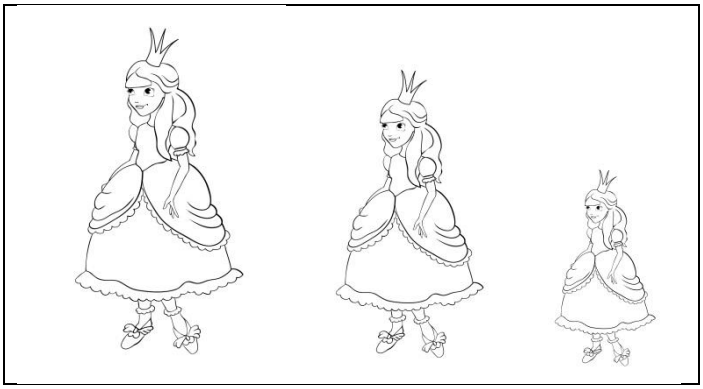

Waar staan de prinsessen van klein naar groot?

Waar staan de koningen van dun naar dik?

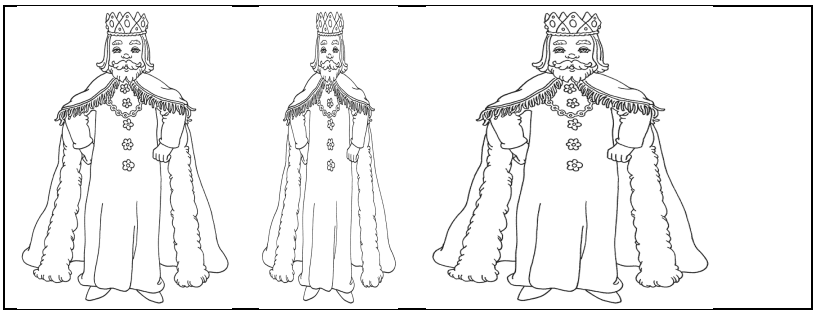

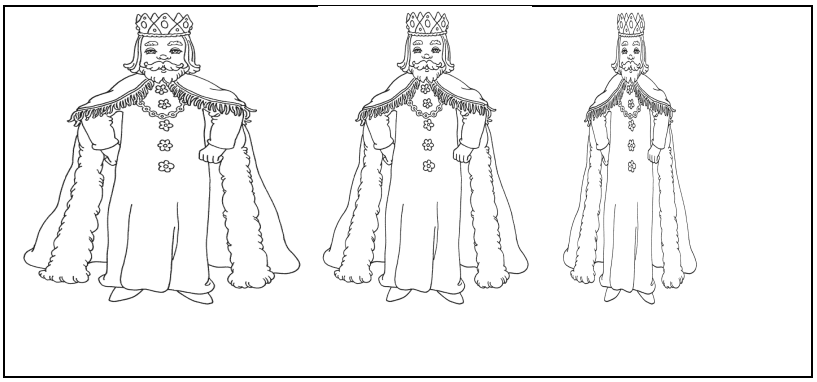

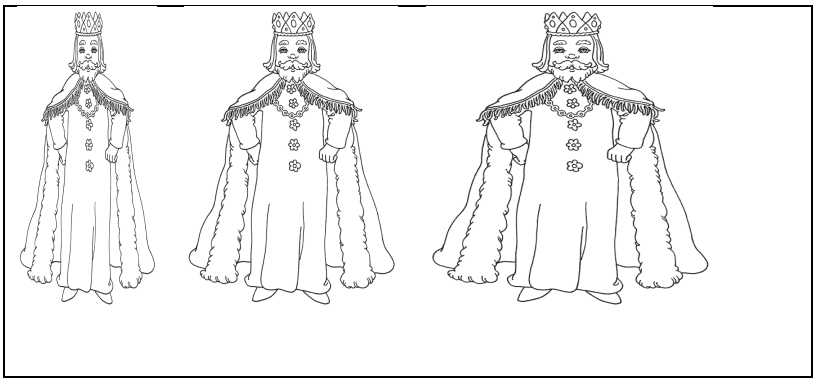

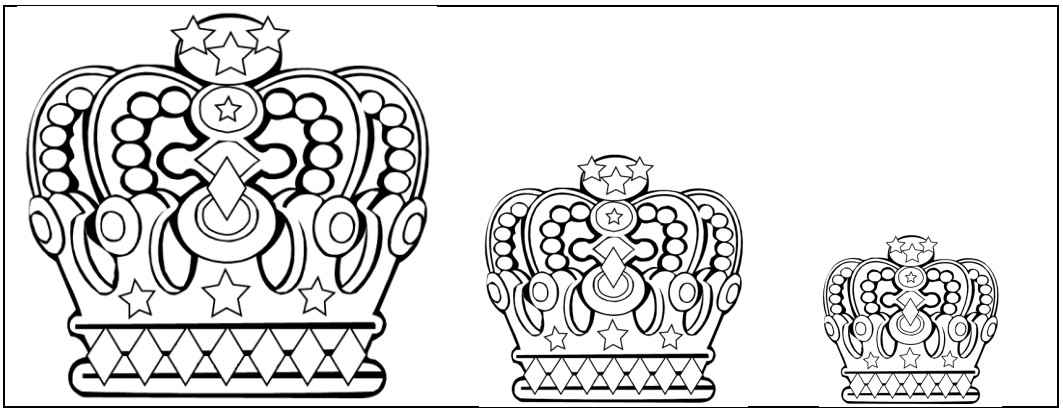

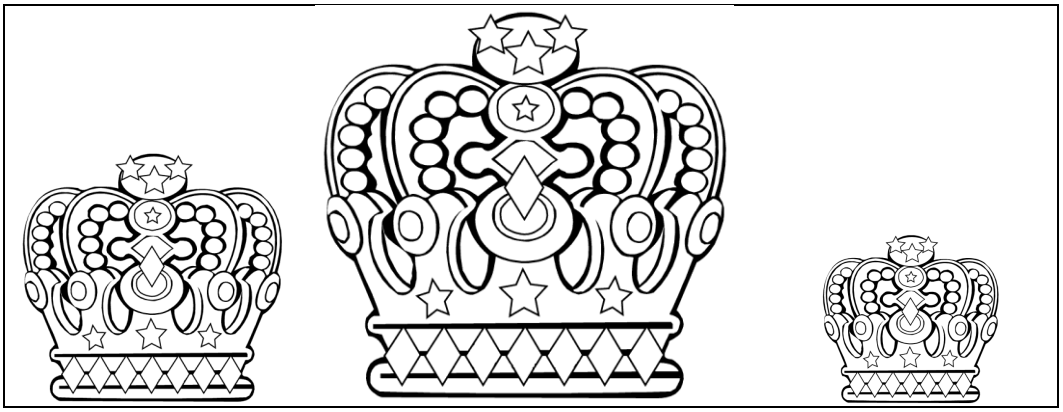

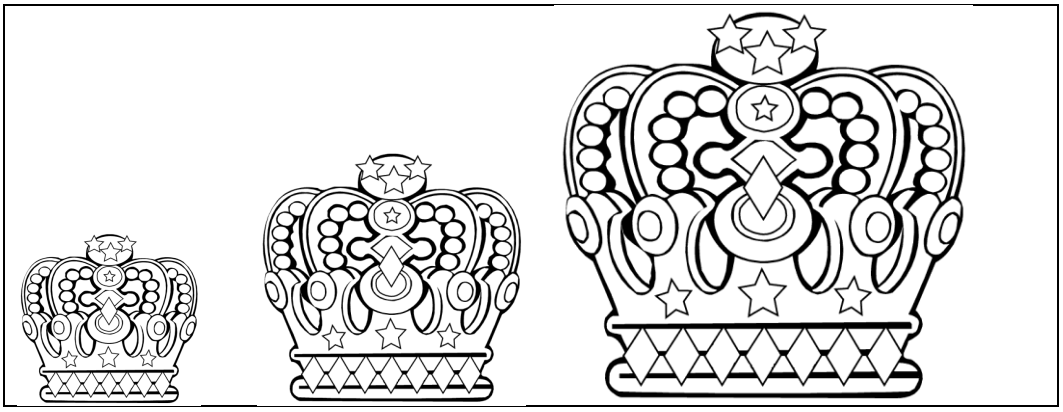

Waar staan de kronen van klein naar groot?

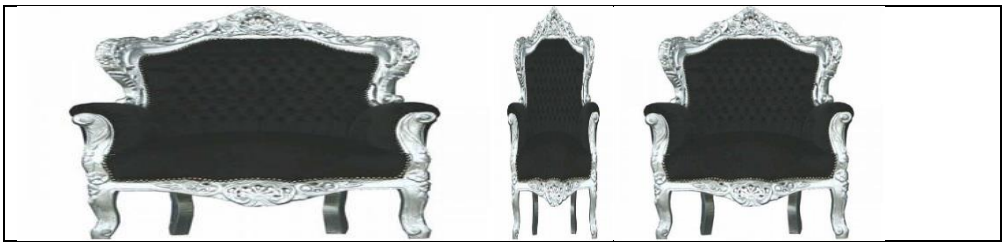

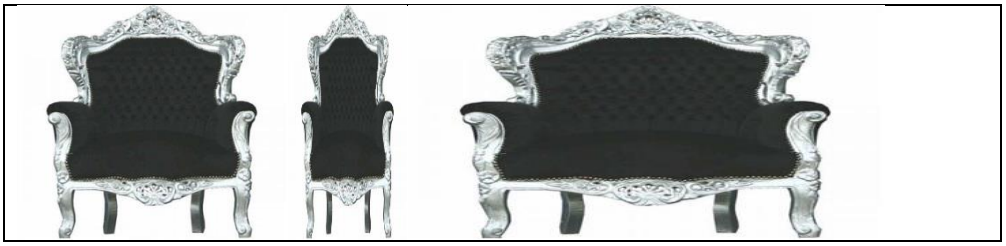

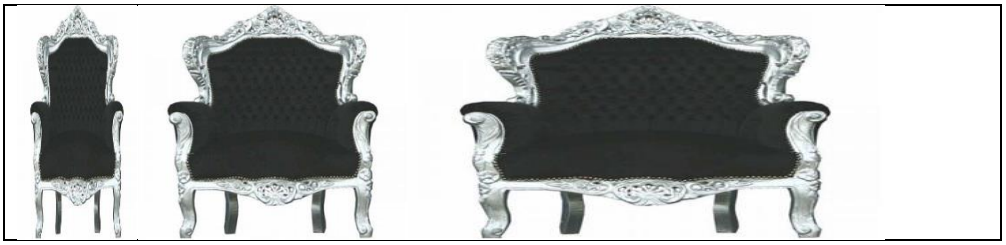

Waar staan de tronen van smal naar breed?

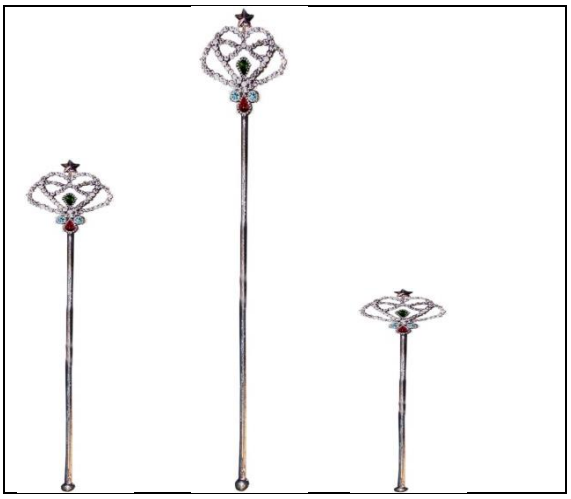

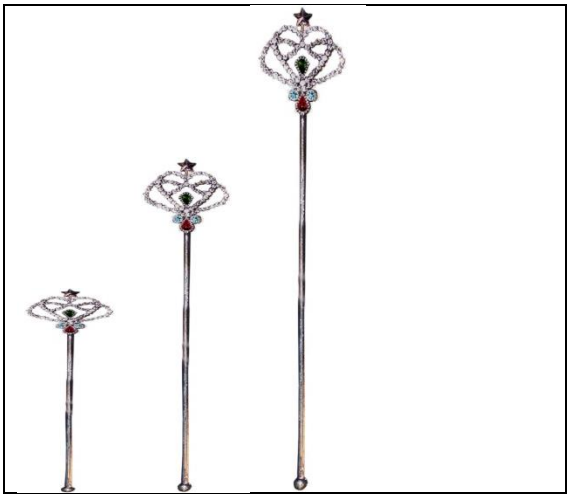

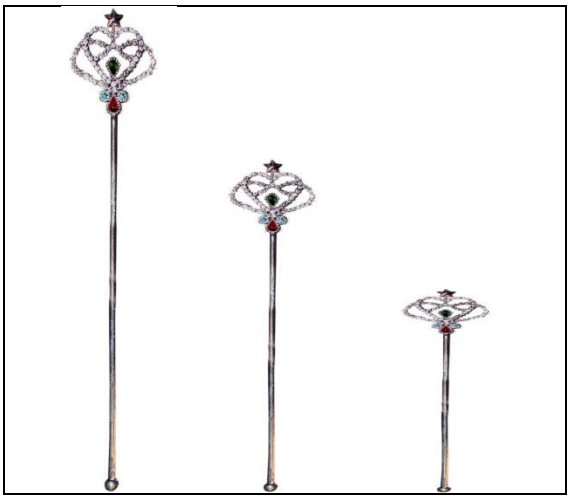

Waar staan de scepters van lang naar kort?

Waar staan de paleizen van laag naar hoog?

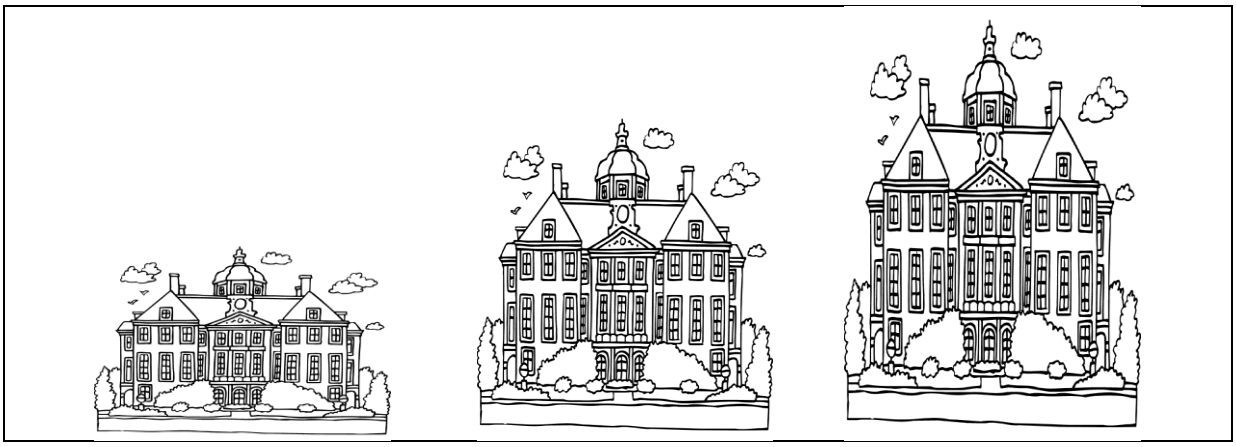

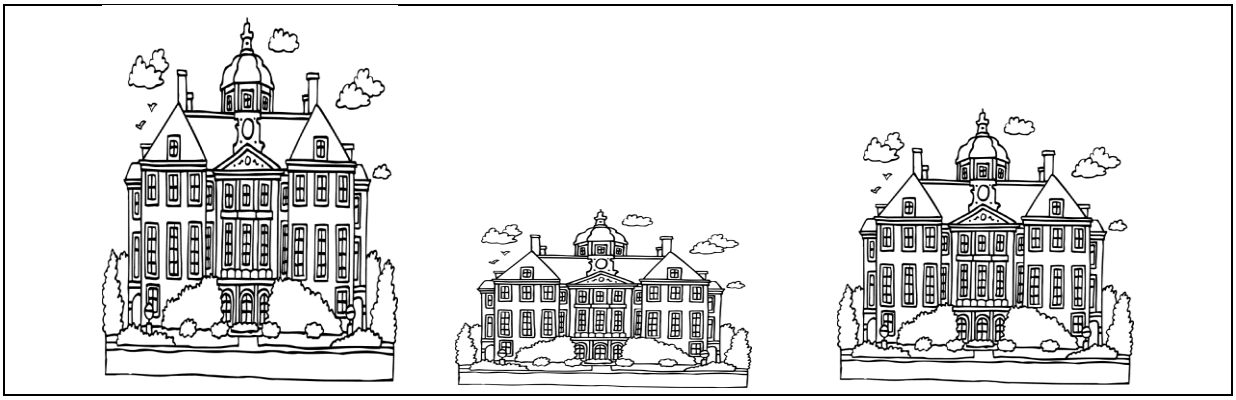

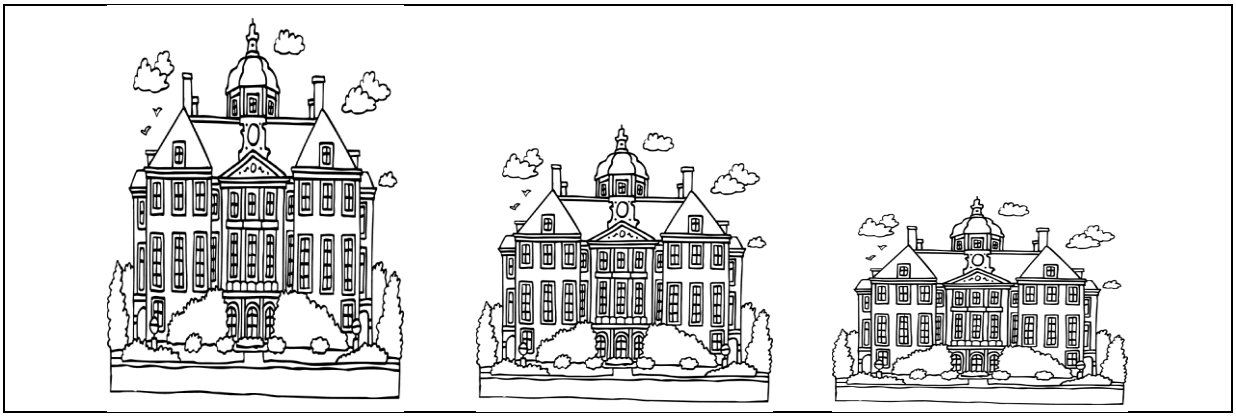

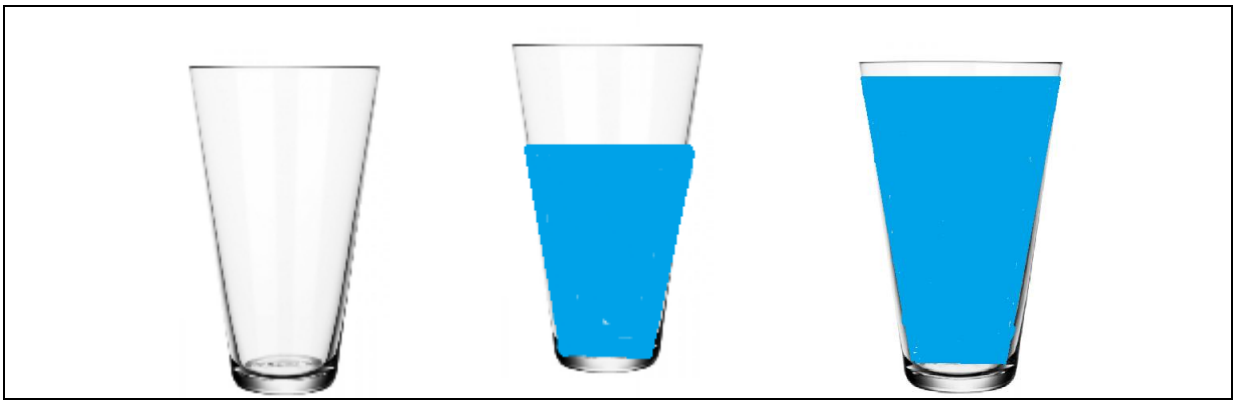

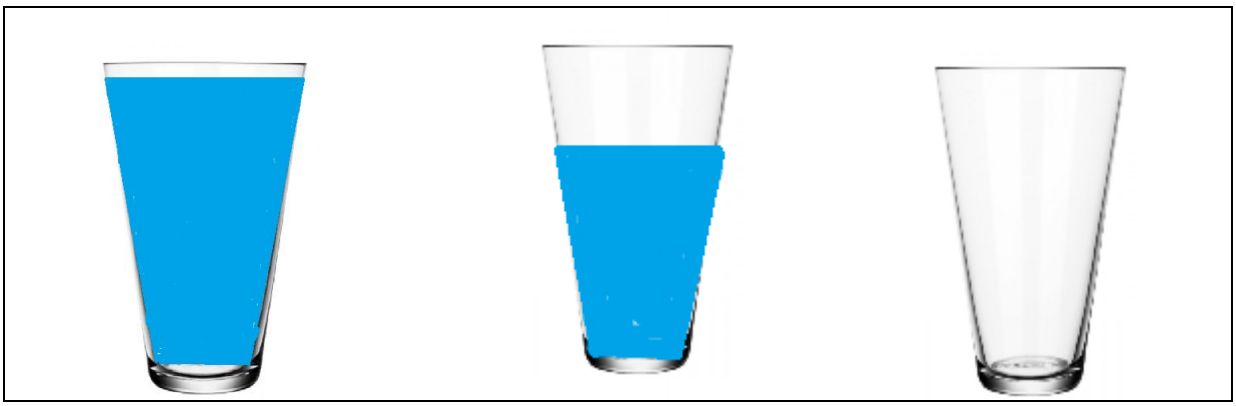

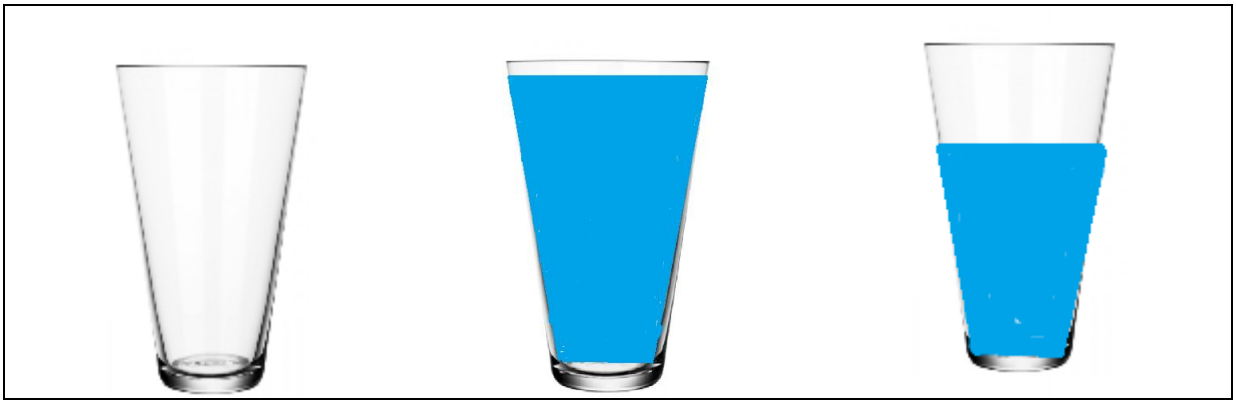

Waar staan de glazen van leeg naar vol?

Waar liggen de munten van klein naar groot?

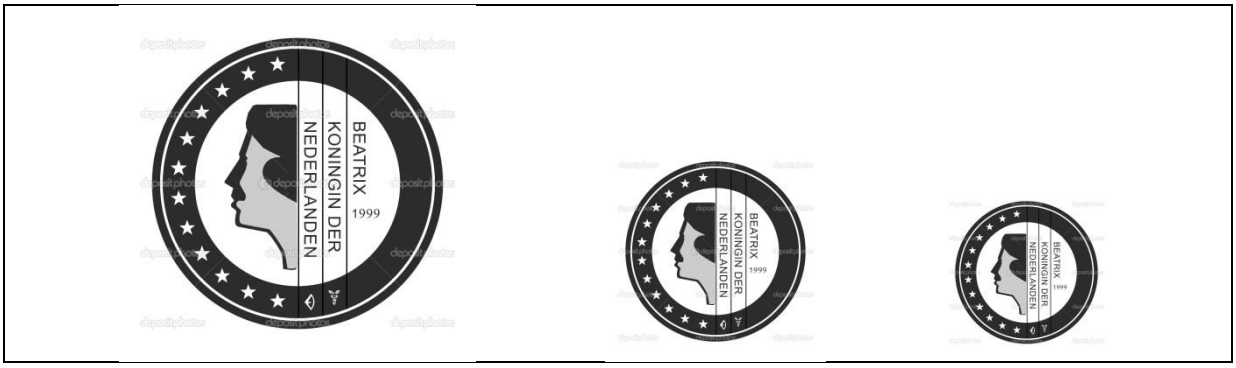

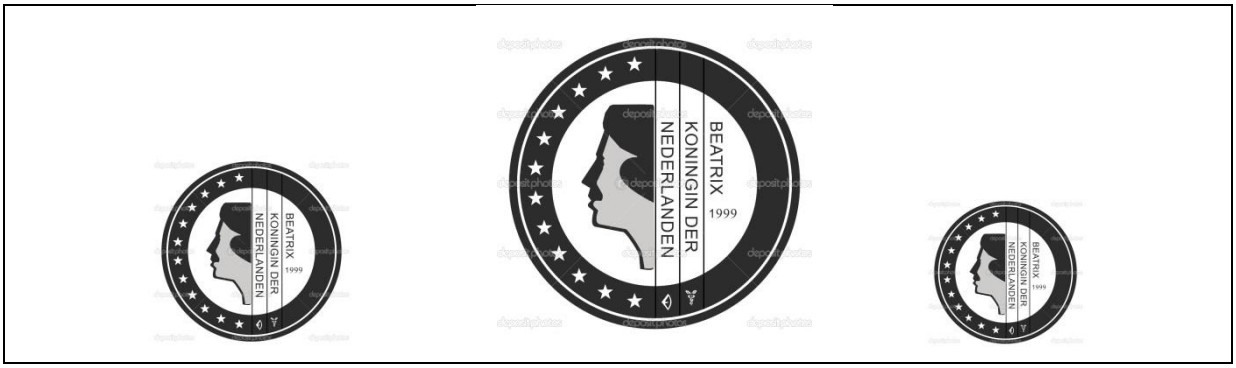

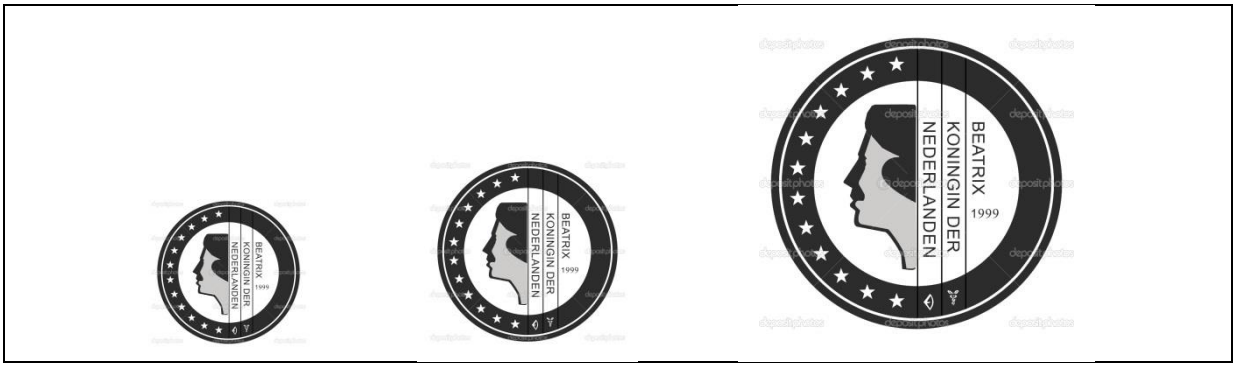