noem de buurgetallen t/m 10

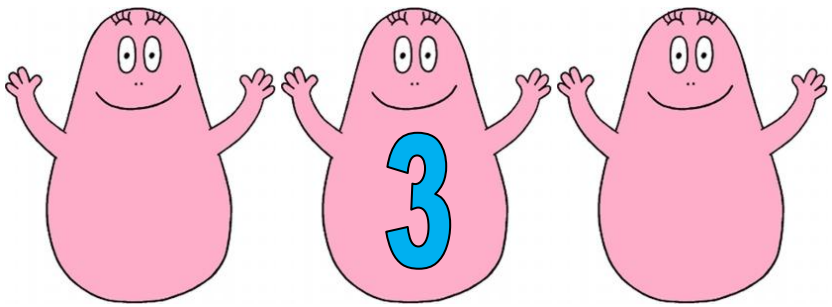

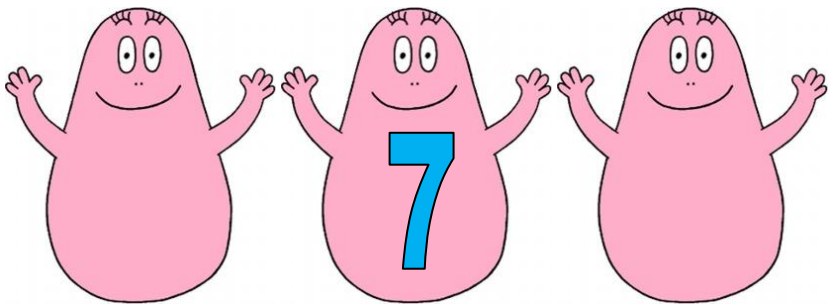

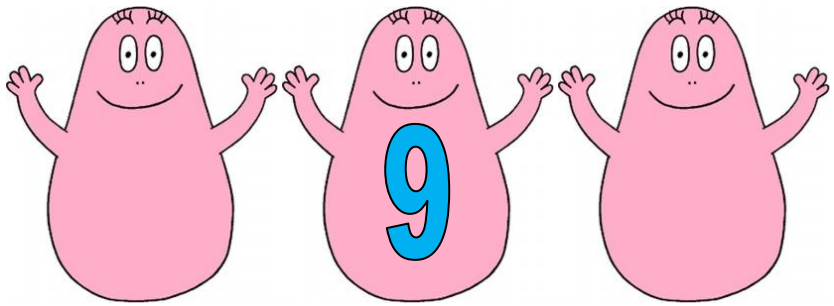
9

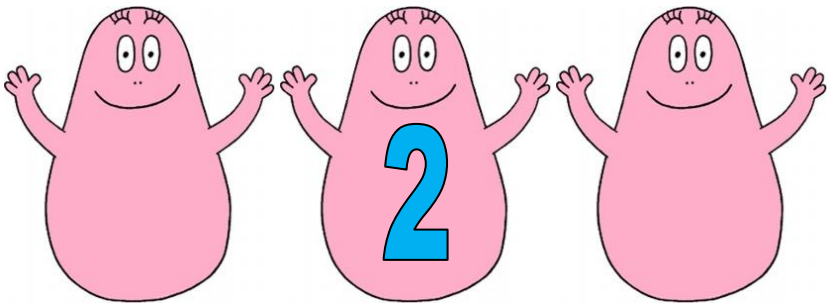
2

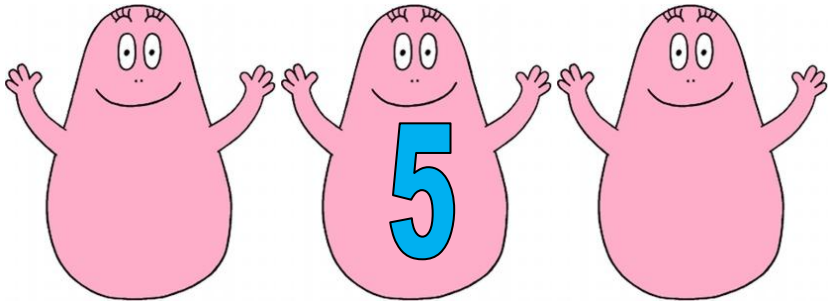
5

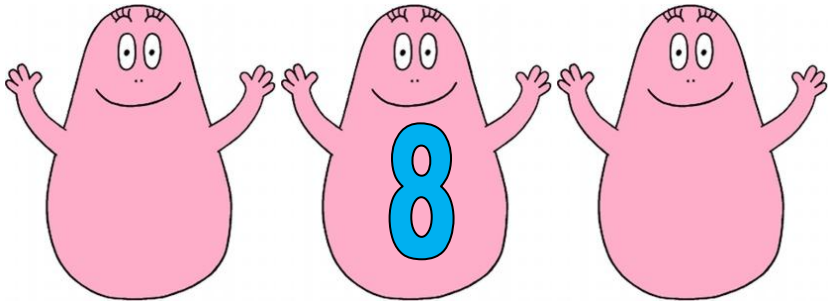
8

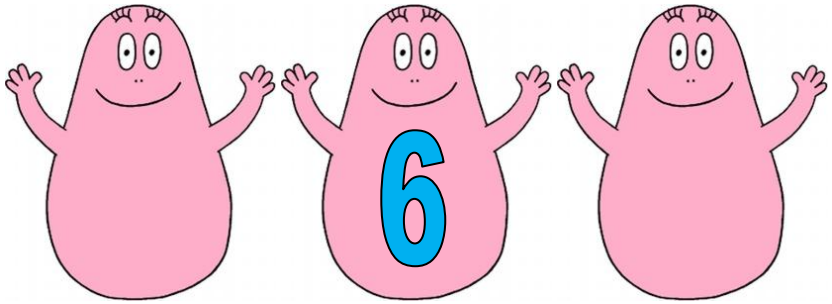
6

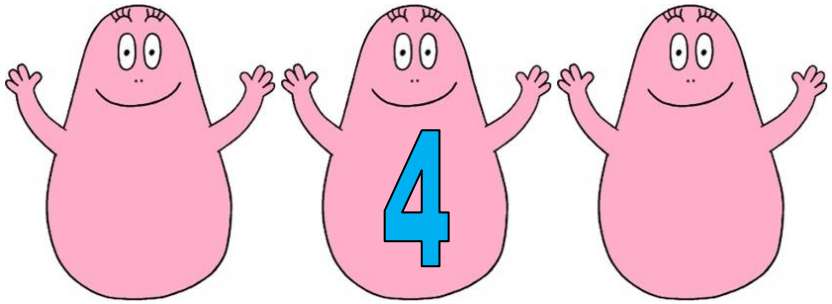
4

noem de buurgetallen t/m 20

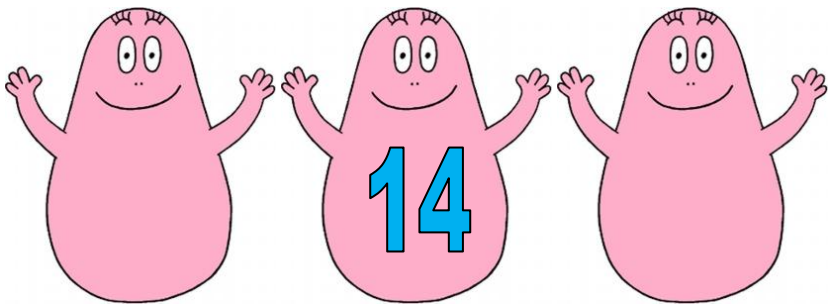

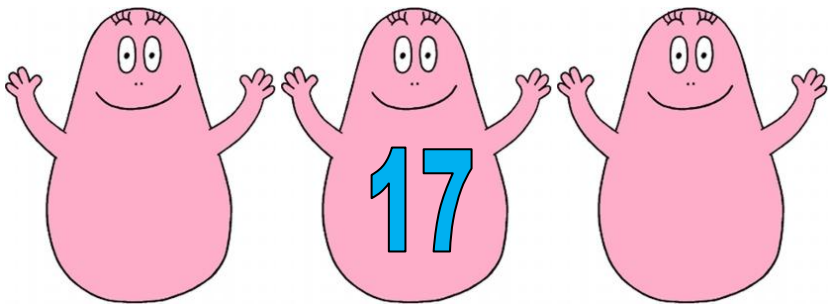

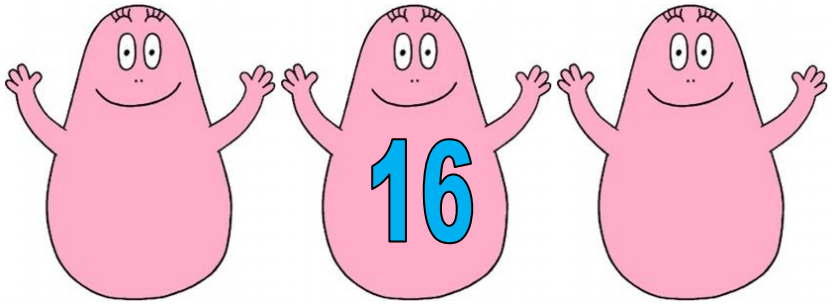
16

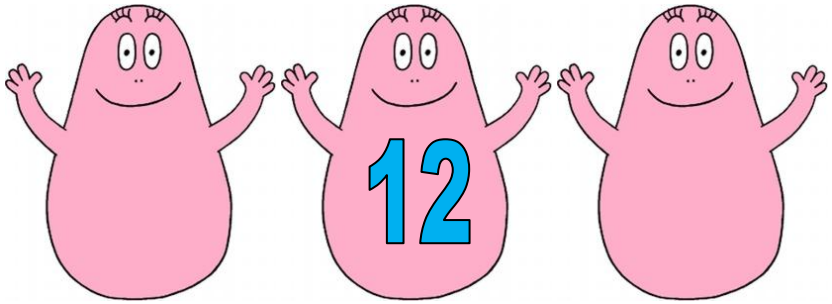
12

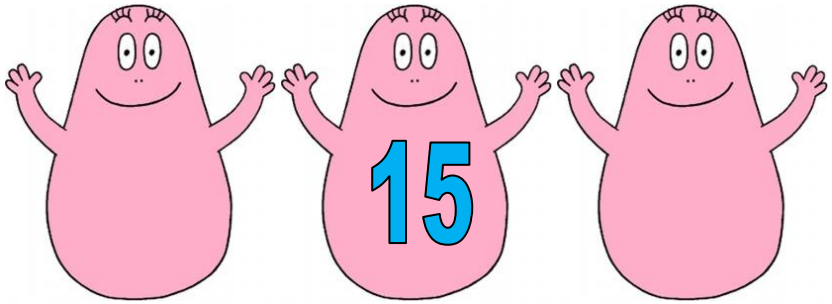
15

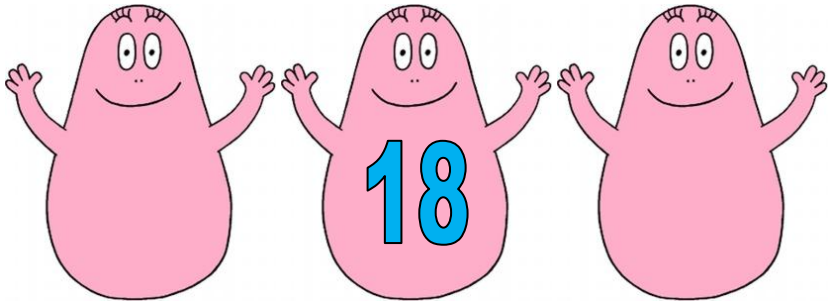
18

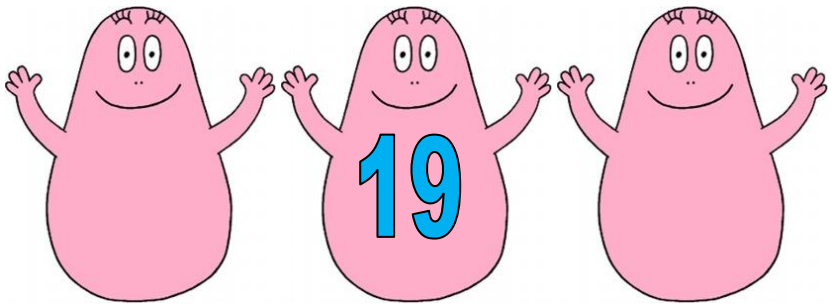
19

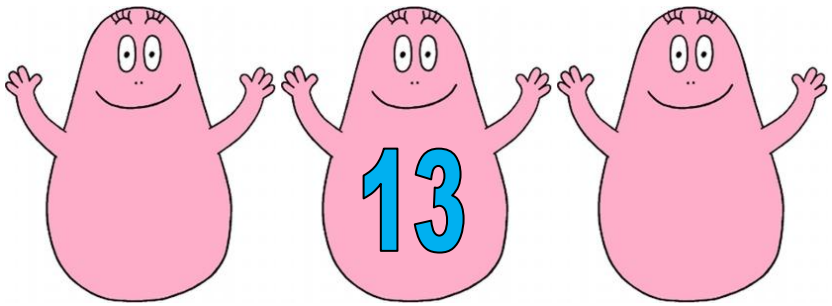
13

wat komt ervoor en wat komt erna?

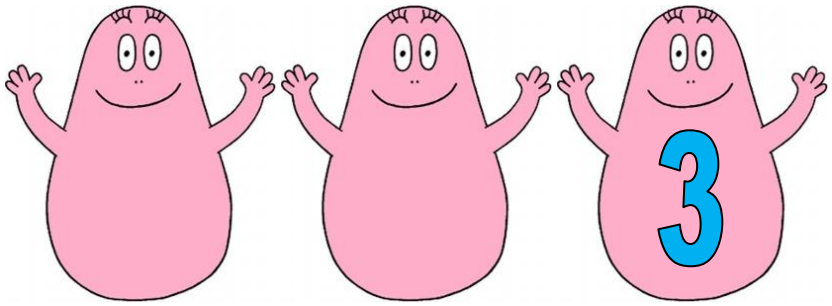

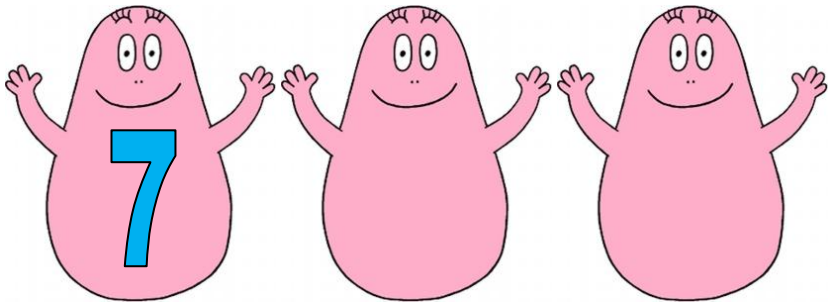

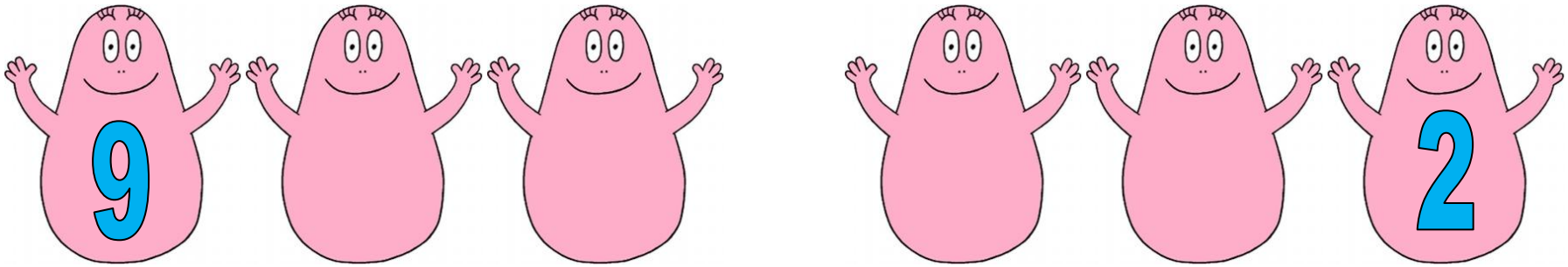
9
2

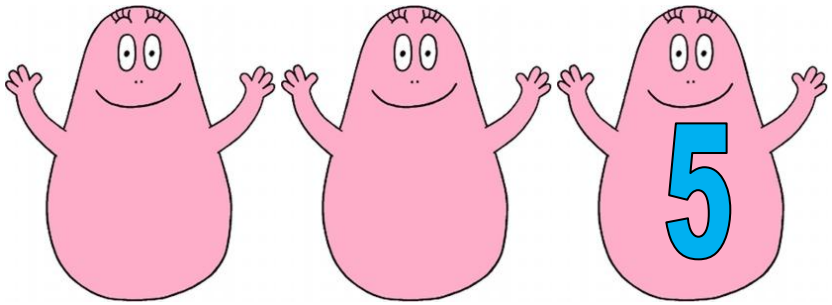
5

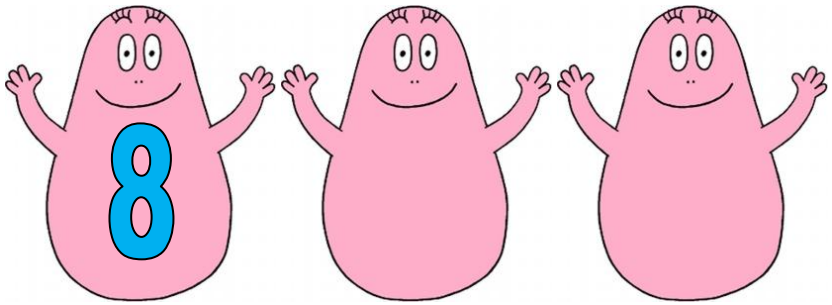
8

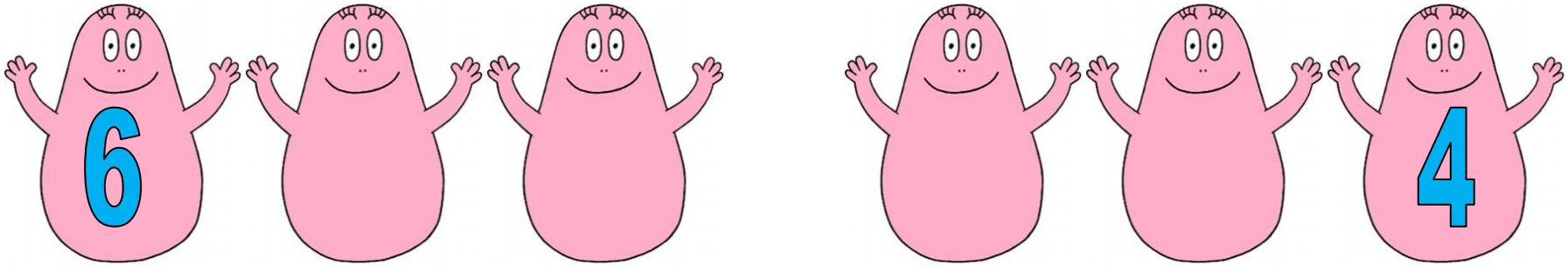
6
4

Hoeveel barbapapa's op het schip?

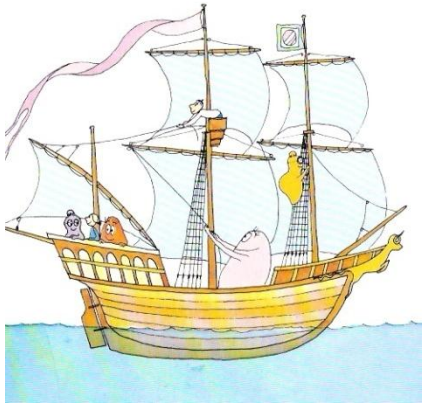

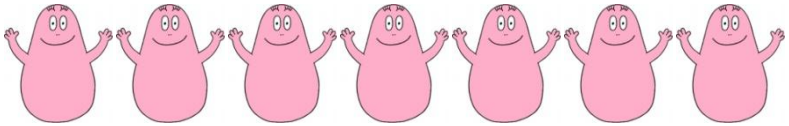

8

4

7

5

3

9

2

7

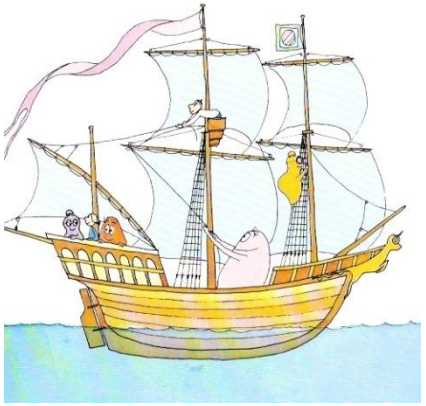

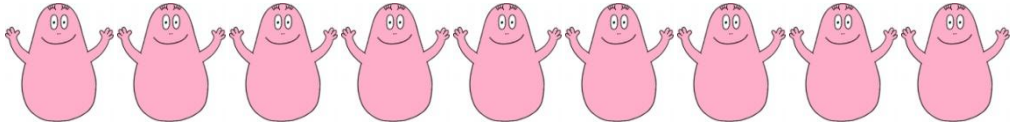

8

4

6

2

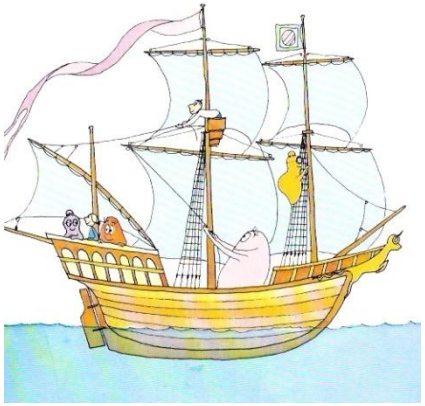

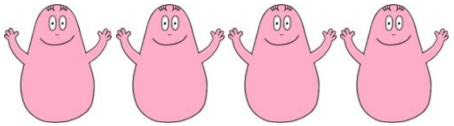

3

6

9

4

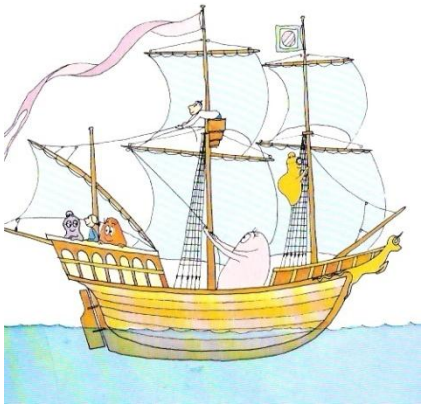

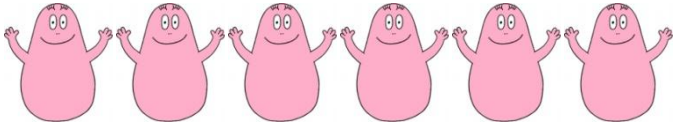

1

7

5

8

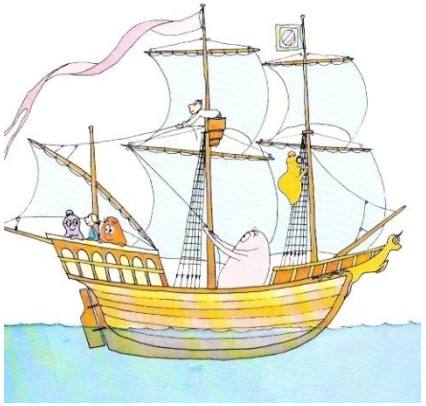

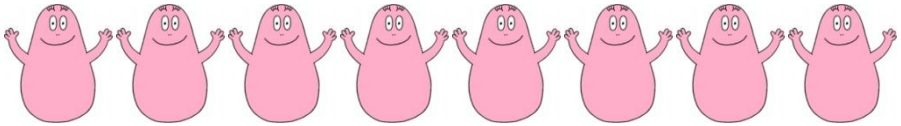

6

4

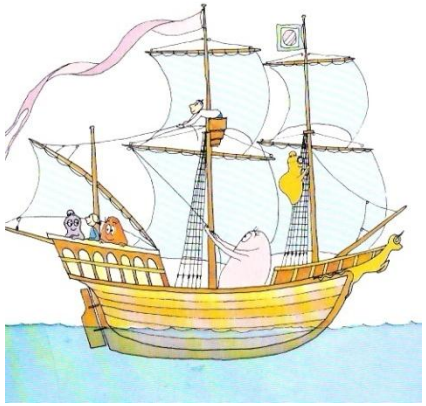

8

3

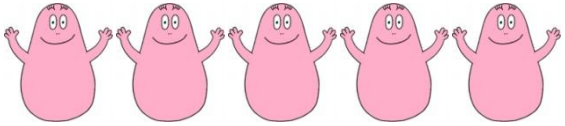

www.jufjanneke.nl

www.jufjanneke.nl

waar is een barbapapa teveel ?

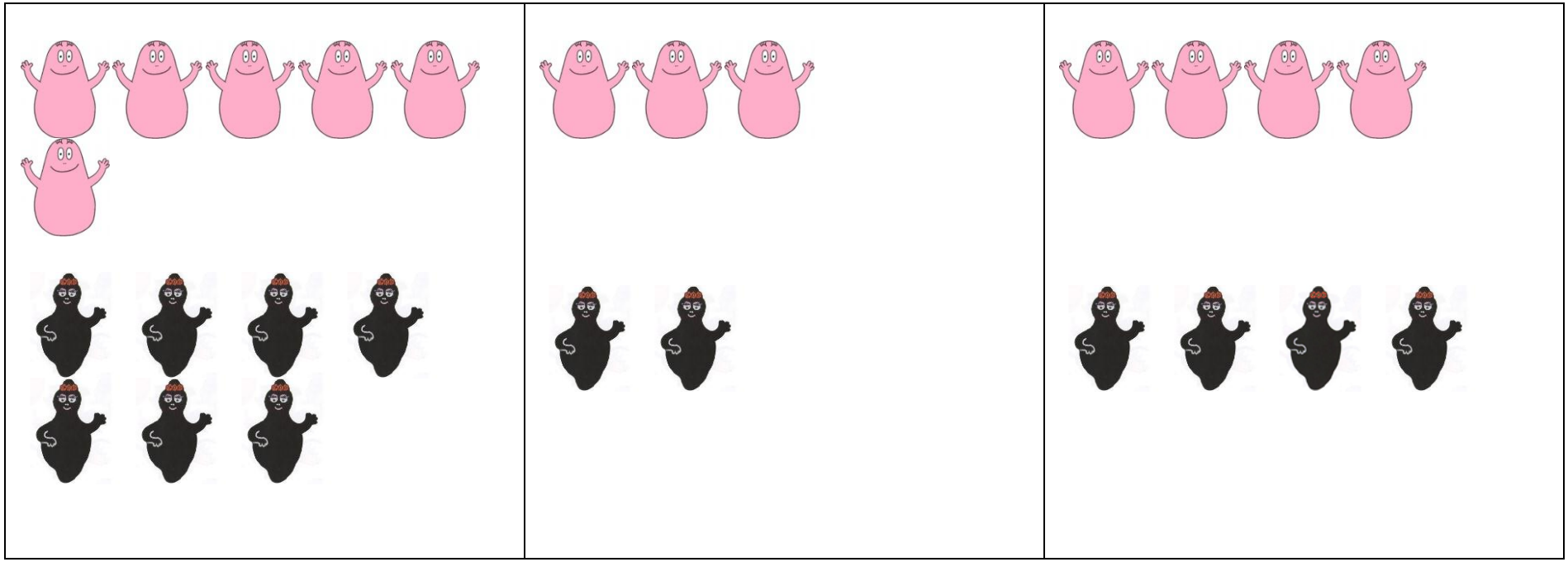

waar is een barbapapa te weinig?

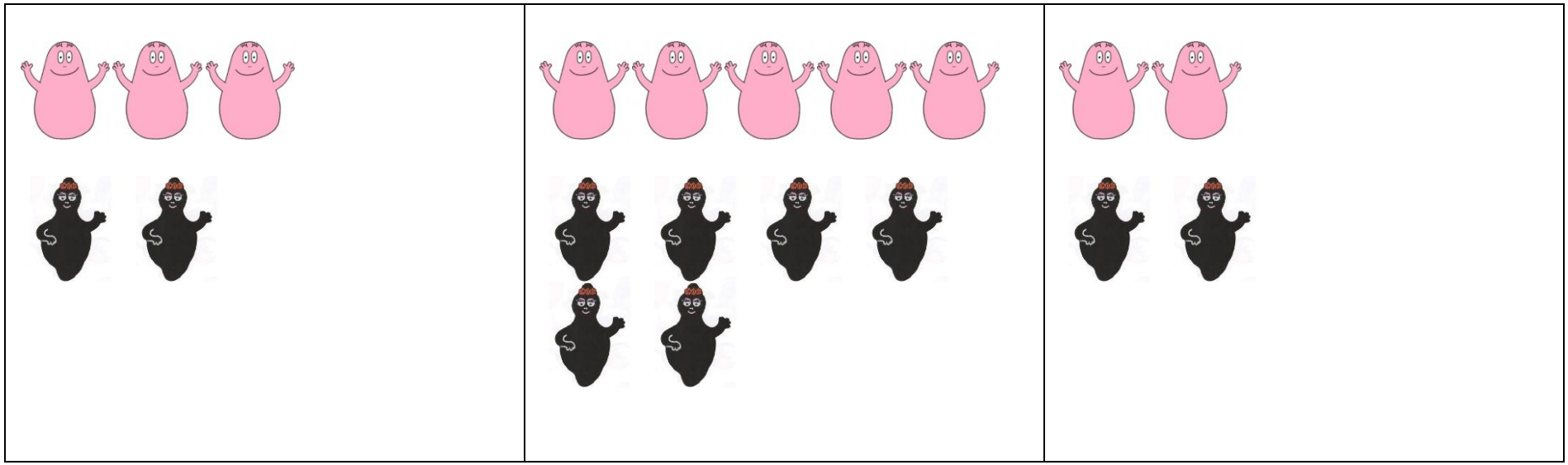

waar zijn evenveel barbapapa's?

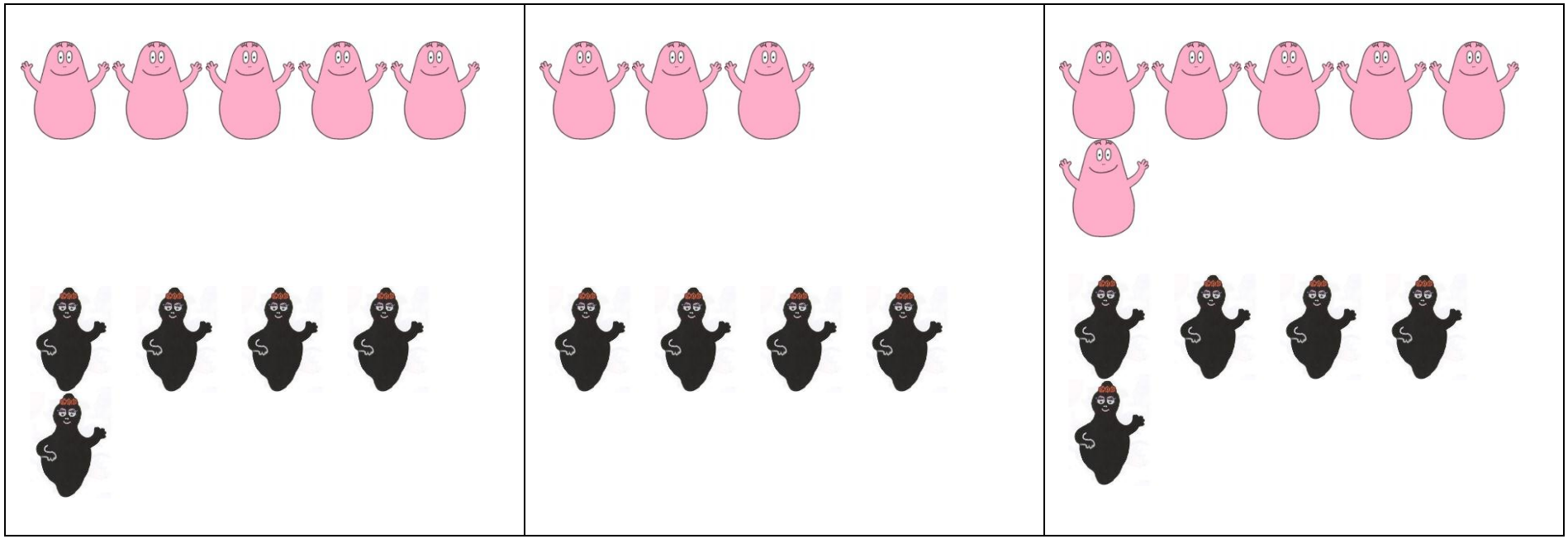

Het kleinste getal

5	3	8

Het grootste getal

9	4	6