Hoeveel dieren tel je?

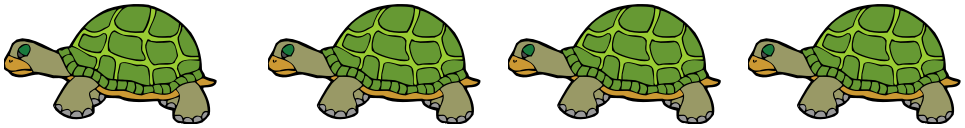	3 4 1 6 5 2
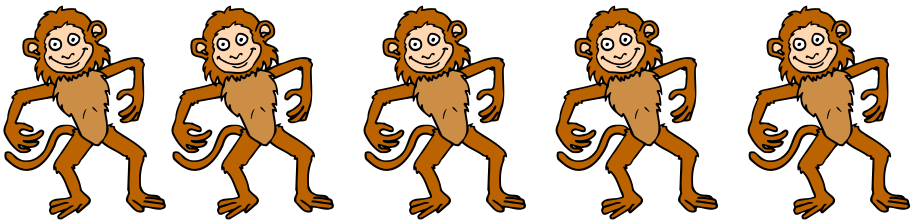	4 6 5 2 1 3
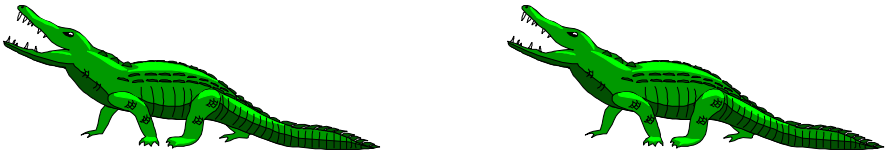	1 6 2 5 3 4
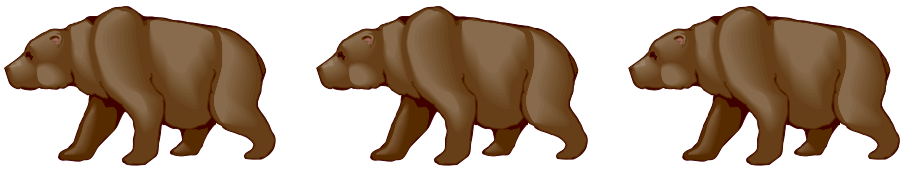	6 3 2 1 5 4
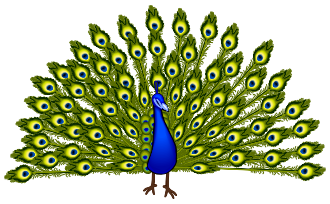	5 3 1 6 4 2
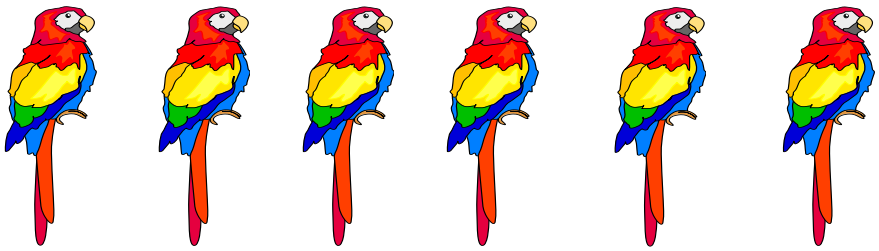	1 4 2 3 6 5
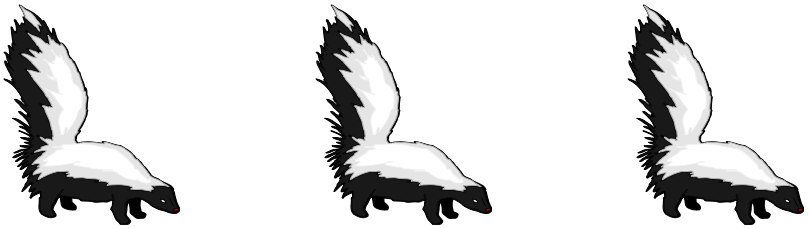	4 3 2 1 6 5