3. optellen

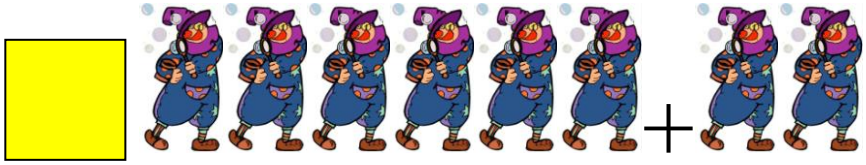	5
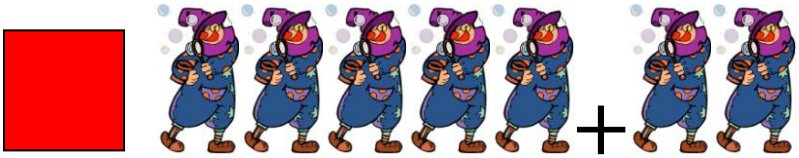	8
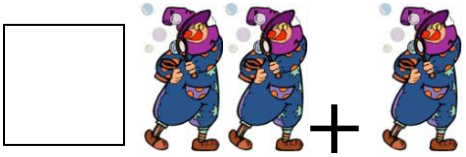	6
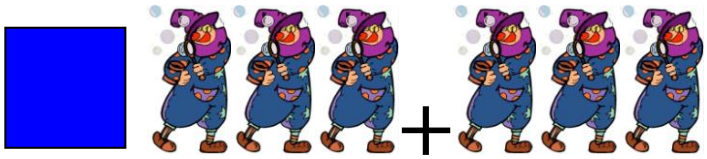	3
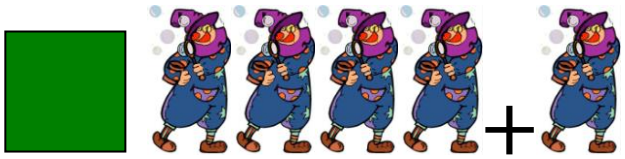	4
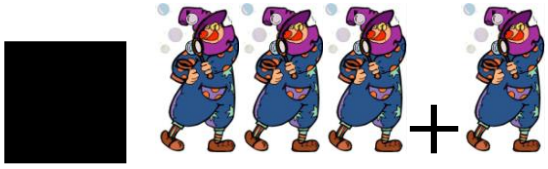	7

antwoorden

	5 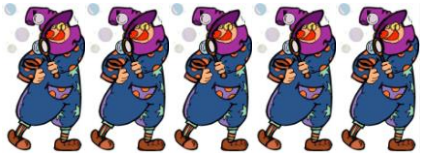
	8 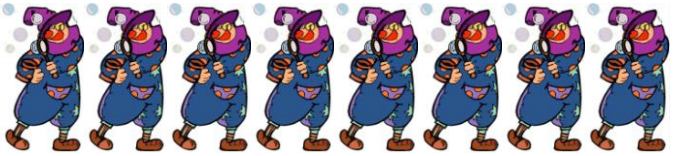
	6 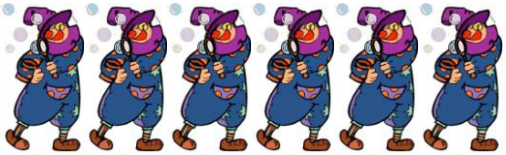
	3 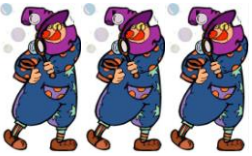
	4 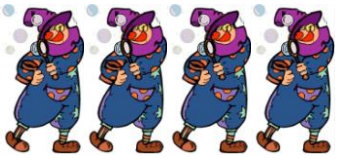
	7 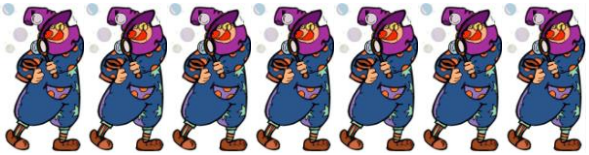